Név: .....

1.

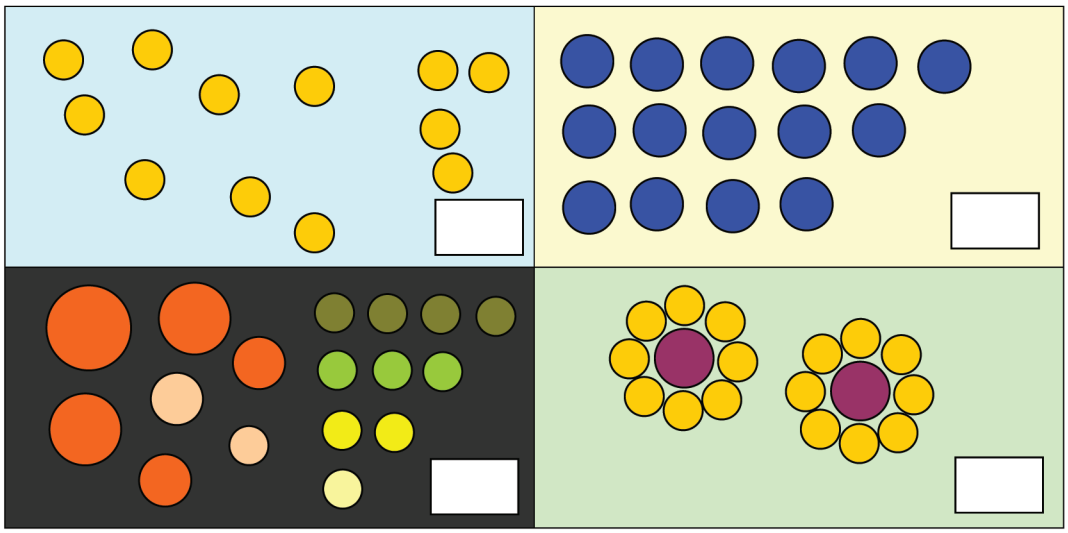

Melyik képen hány pötty van? Írd mellé a számtáblára!

2.

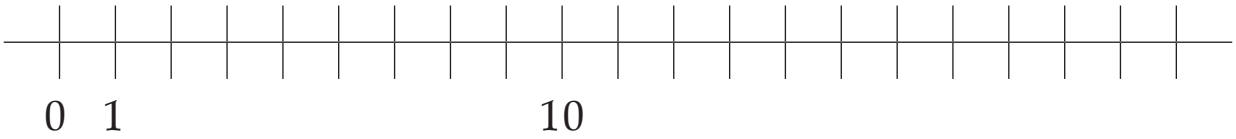

Jelöld pöttyel a fenti négy szám helyét ezen a számvonalon:

3.

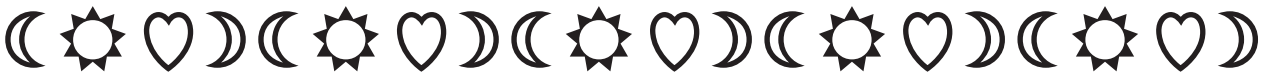

Színezd ki pirossal azt a rajzot, amelyik a sor elejétől a hetedik! Sárgával színezd a negyediket! Narancssárga legyen a tizennegyedik! És zöldre színezd a sor végétől számított tizenkettediket!

4. Írd le a következő számok szomszédjait! Ügyelj a jelekre!

___ < 5 < ___

___ < 15 < ___

___ < 9 < ___

___ < 12 < ___

5.

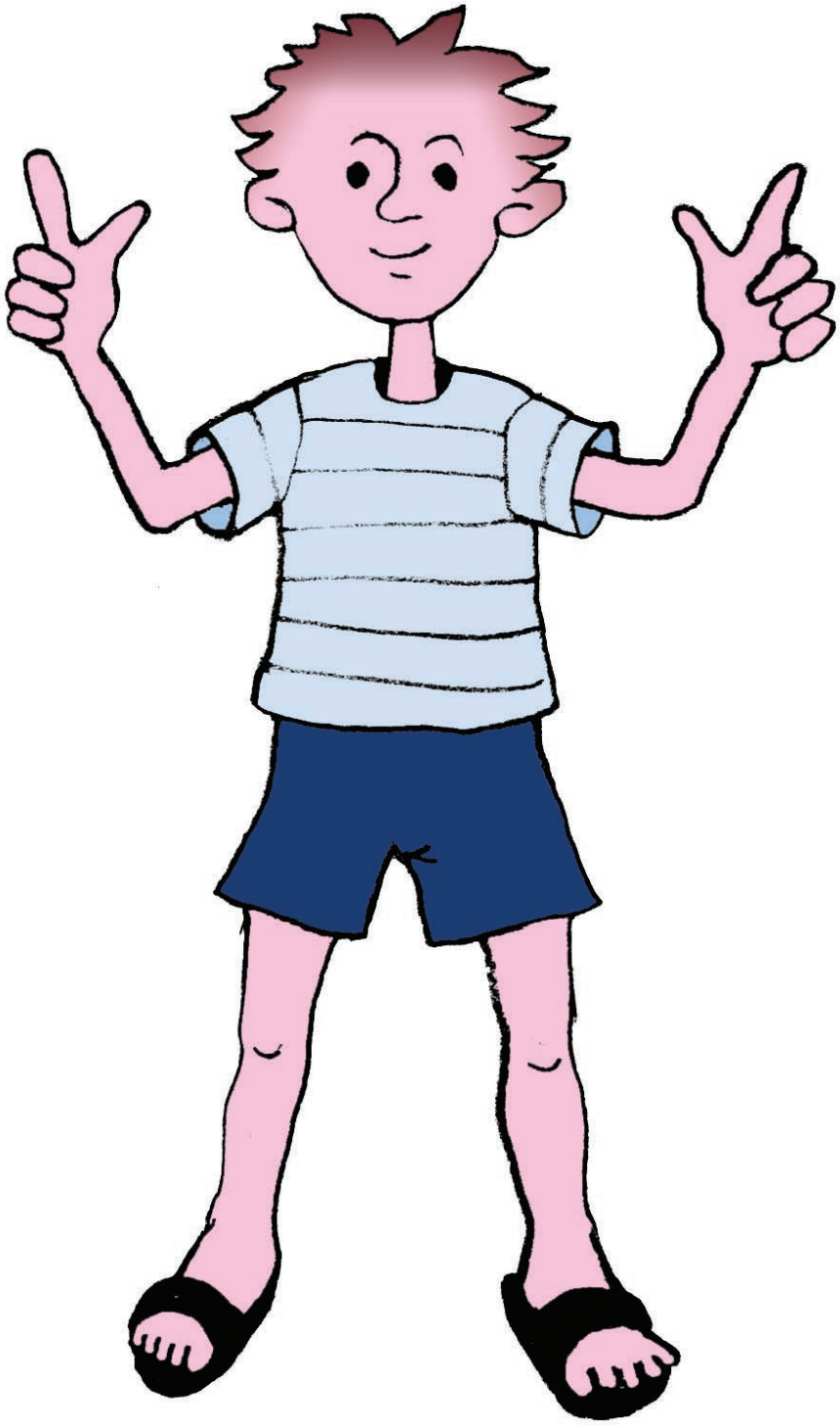

Az előbbi feladat számai közül karikázd be kékkel a páratlanokat!

$$7 + 7 = 14$$

$$14 - 7 = 7$$

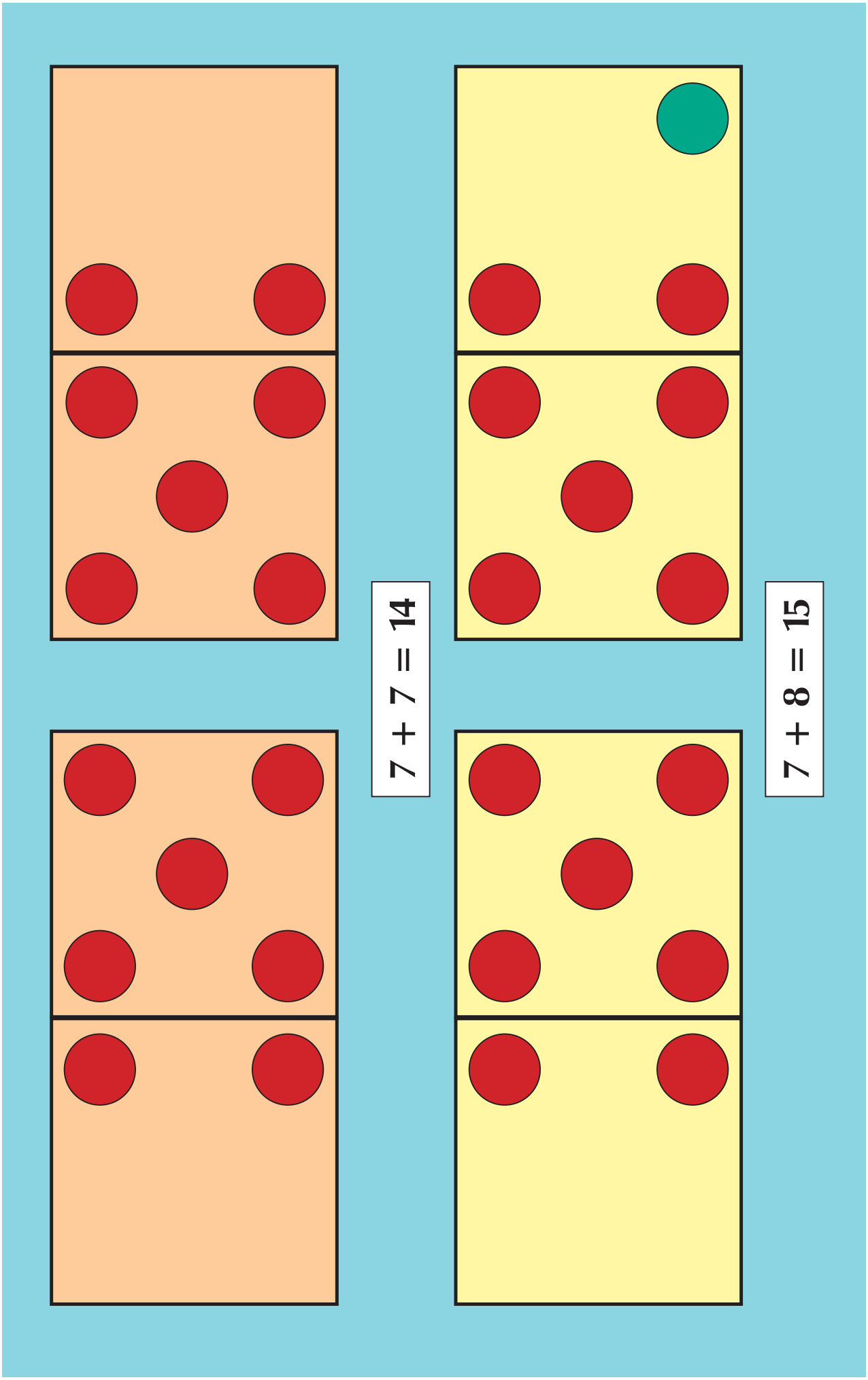
7 + 7 = 14
7 + 8 = 15

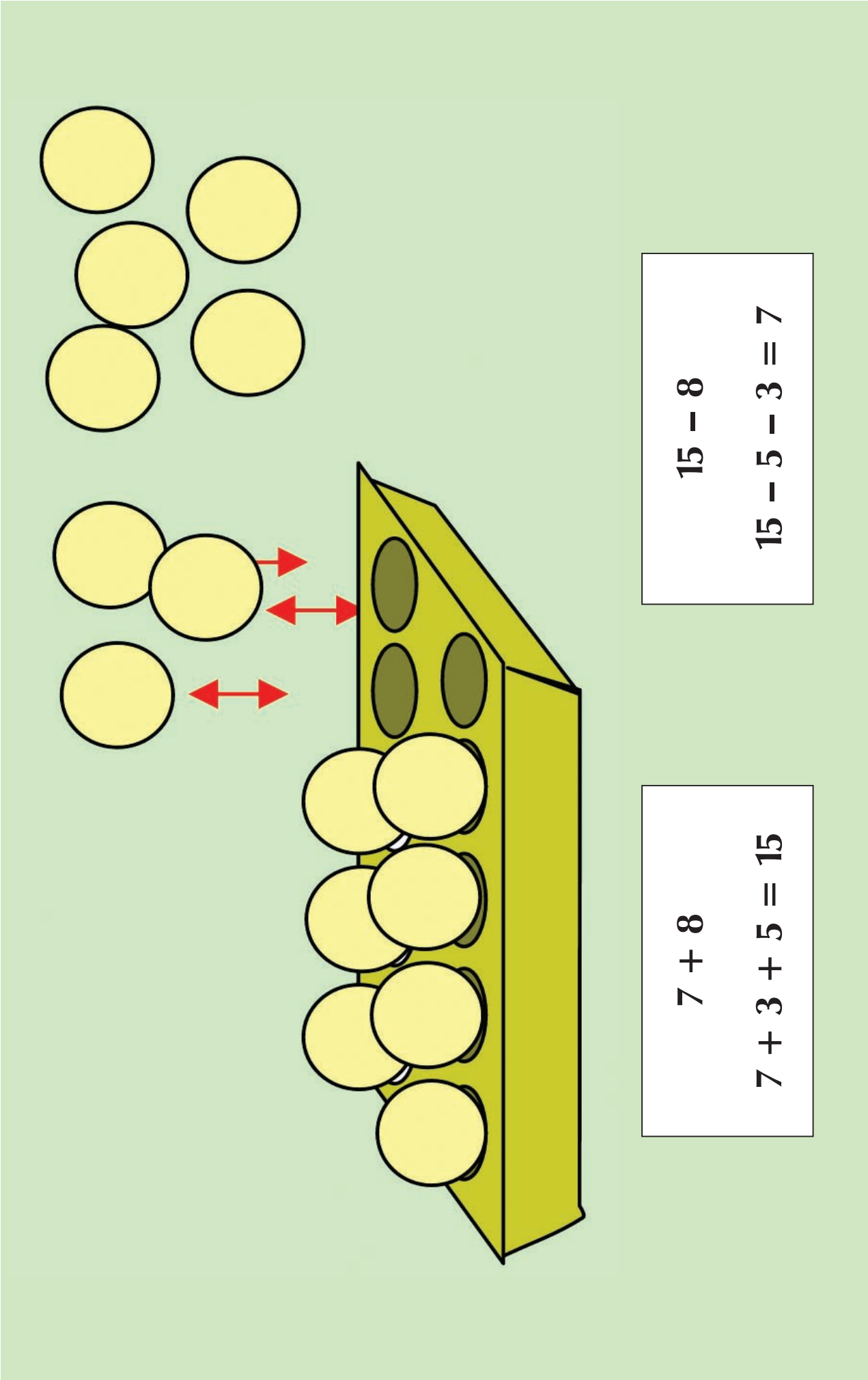
7 + 8
7 + 3 + 5 = 15
15 – 8
15 – 5 – 3 = 7

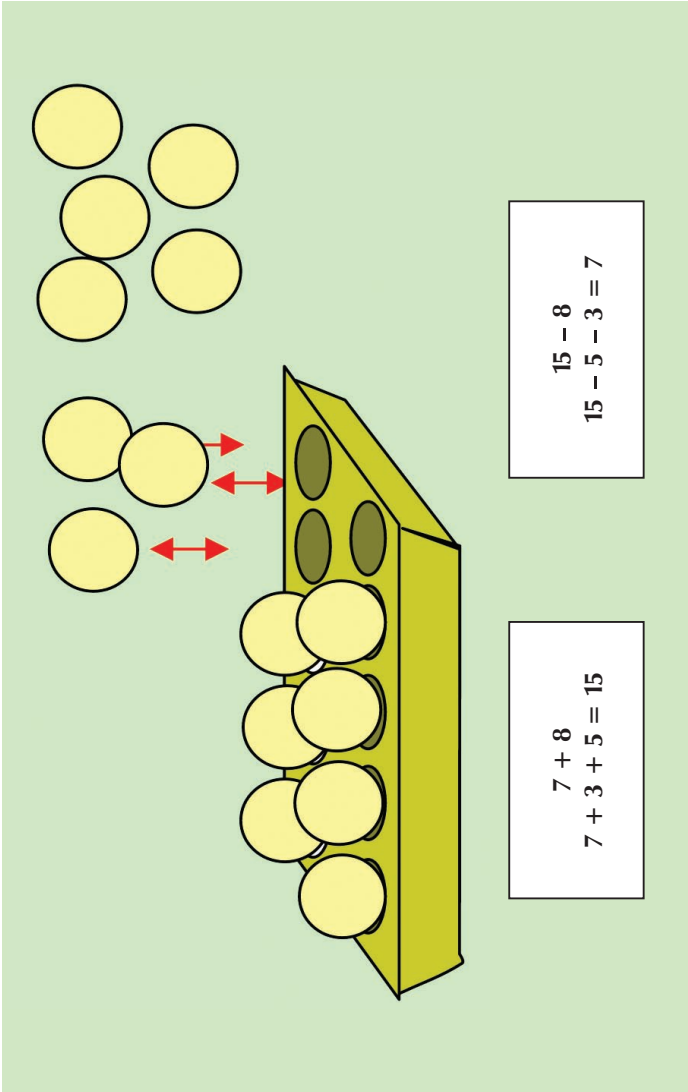
15 – 8
15 – 5 – 3 = 7
7 + 8
7 + 3 + 5 = 15

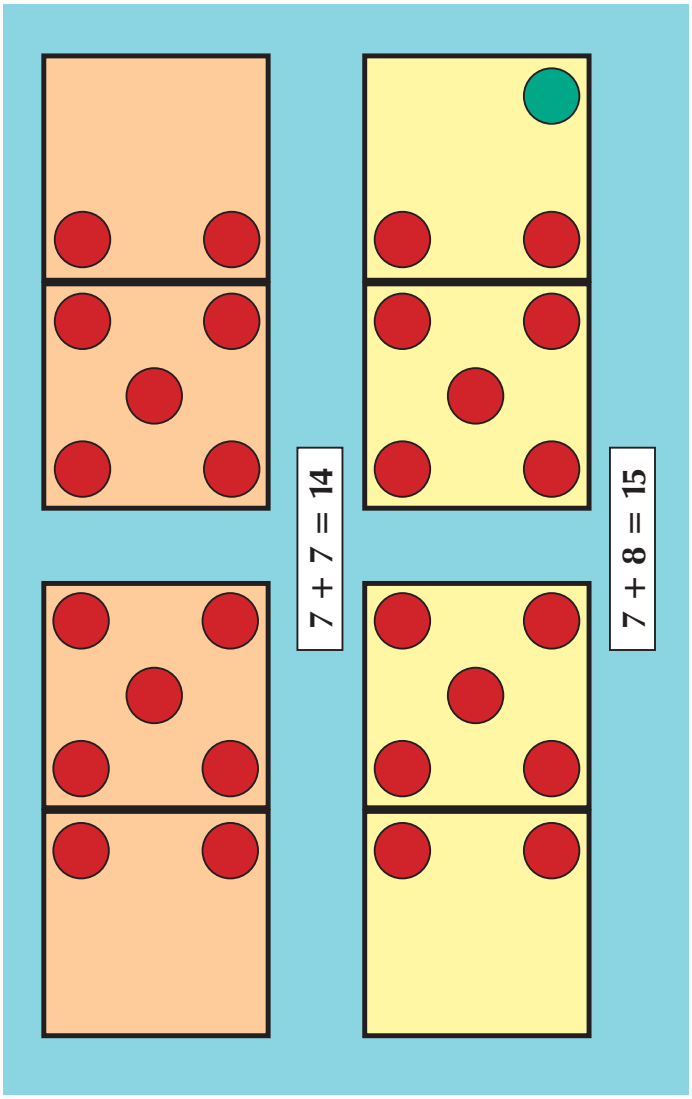
7 + 7 = 14
7 + 8 = 15

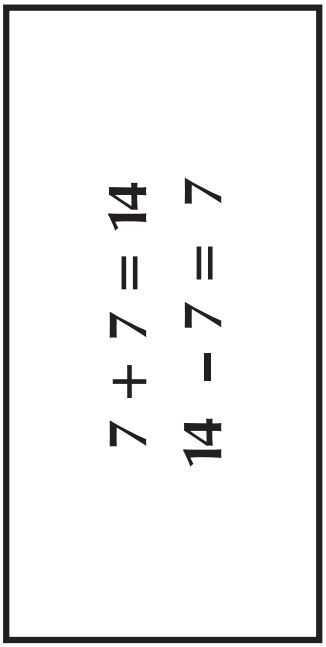
7 + 7 = 14
14 – 7 = 7

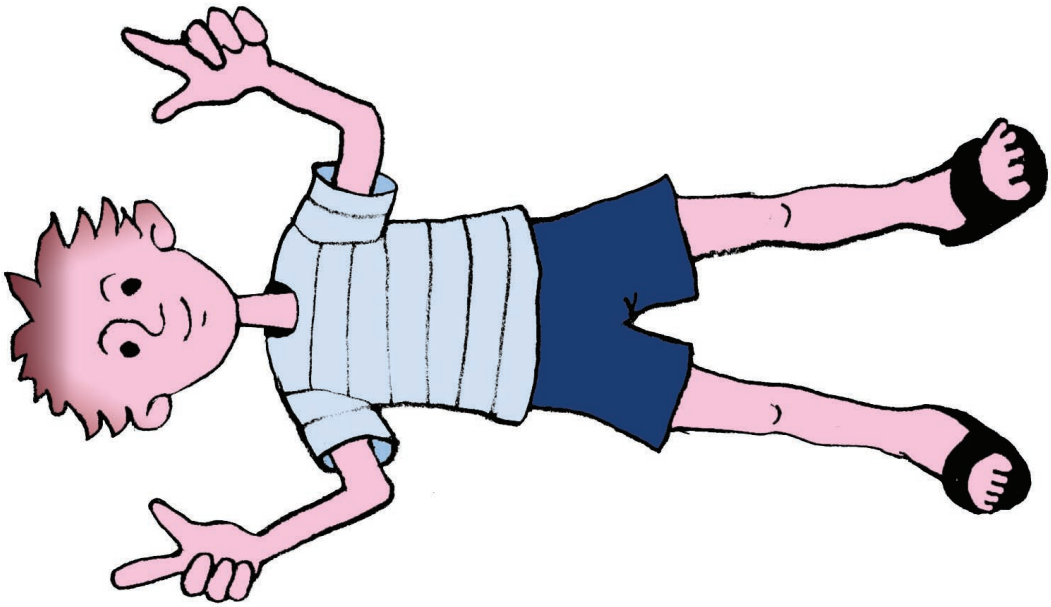

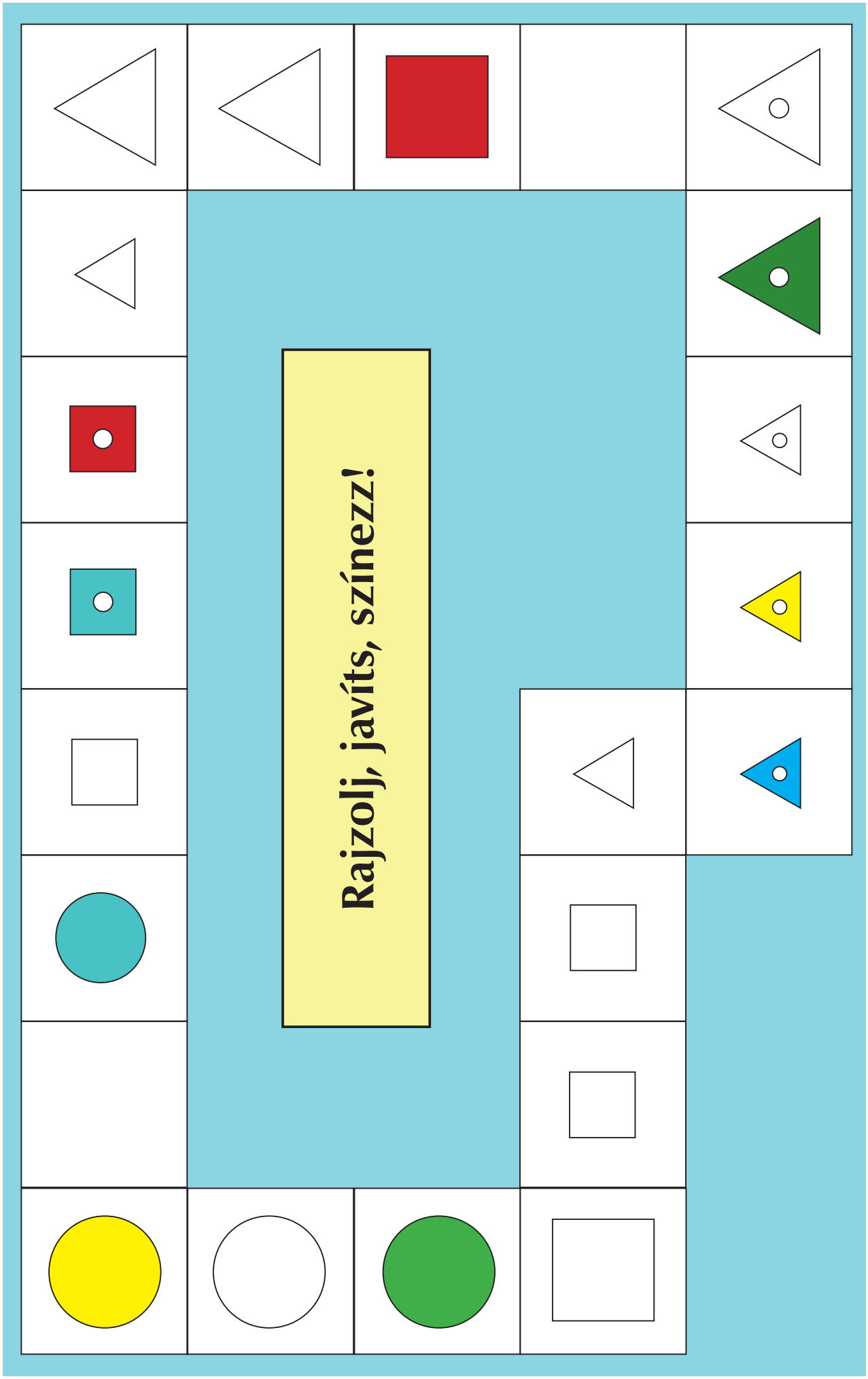
Rajzolj, javíts, színezz!

Név: .....

## 1. Mi változott? Írd le számtannyelven!

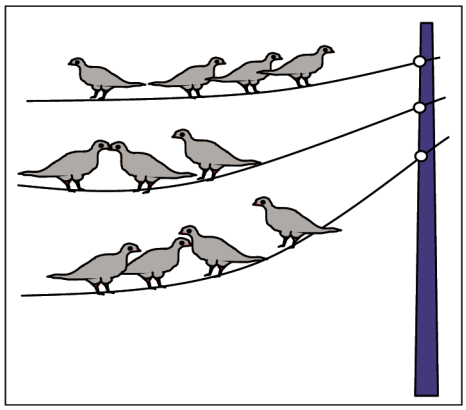

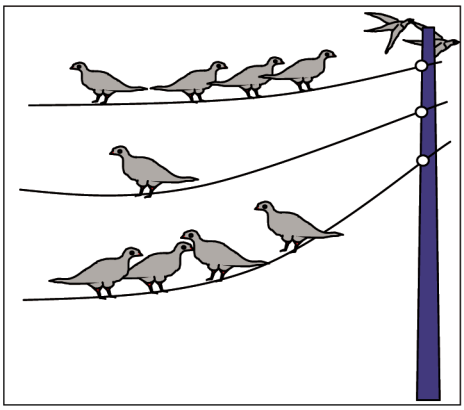

| | | | | | |
|---|---|---|---|---|---|

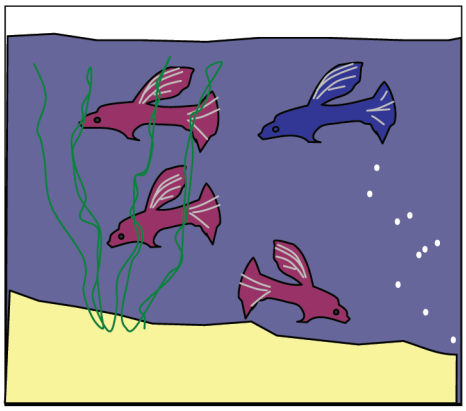

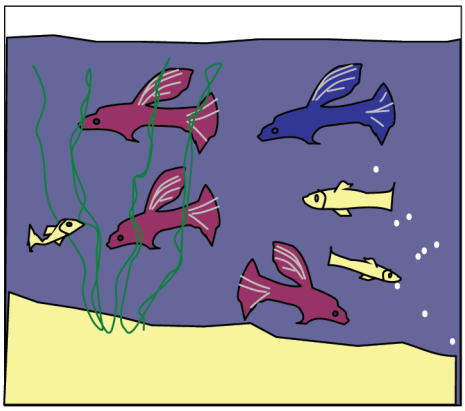

| | | | | | |
|---|---|---|---|---|---|

## 2.

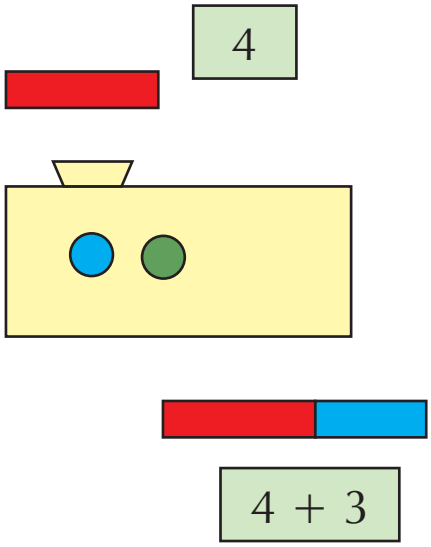

Számítsd ki! Ellenőrizd!

| | | | | | | | | | | | | | | | | |
|---|---|---|---|---|---|---|---|---|---|---|---|---|---|---|---|---|
| 1 | 3 | – | 2 | = | | | | | | | | 9 | + | 5 | = | | |
| | | | | | | | | | | | | | | | | | |
| | 8 | + | 6 | = | | | | | | | | 7 | + | 7 | = | | |
| | | | | | | | | | | | | | | | | | |
| | 5 | + | 7 | = | | | | | | | 1 | 8 | – | 9 | = | | |
| | | | | | | | | | | | | | | | | | |
| 1 | 1 | – | 7 | = | | | | | | | 1 | 7 | – | 8 | = | | |

| | |
|---|---|
| | |
| | |
| | |
| | |
| | |
| | |

| 4 | 4 + 3 |
|---|---|
| | |
| | |
| | |
| | |
| | |
| | |